REGISTRE, POR MEIO DE DESENHO, QUANTAS CRIANÇAS FORAM NECESSÁRIAS PARA FORMAR AS FIGURAS GEOMÉTRICAS ABAIXO:

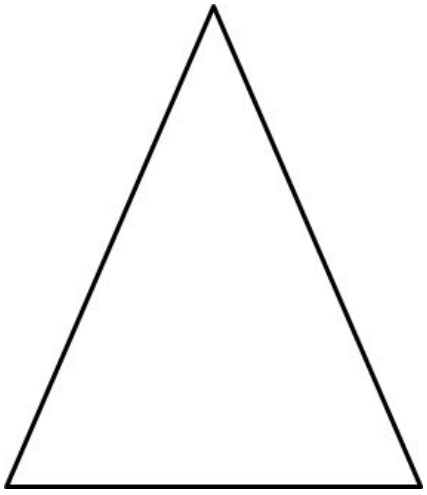	
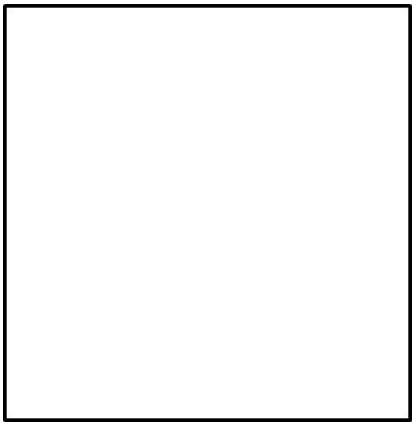	
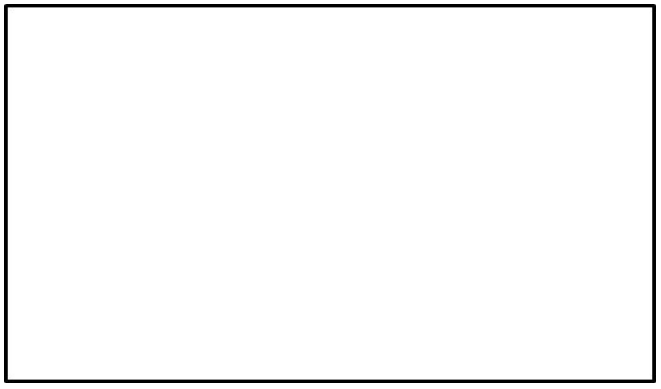	