Atividades complementares MAT1_16GRM08

1.

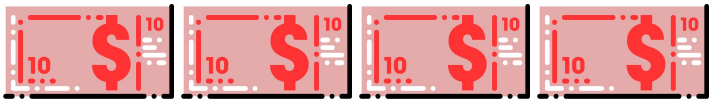

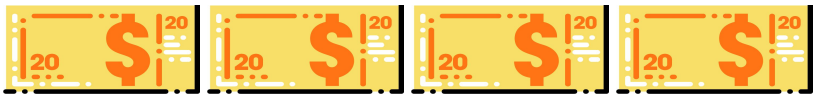

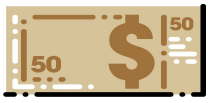

OBSERVE OS VALORES DOS QUADROS E COMPLETE, DESENHANDO AS CÉDULAS, ATÉ FORMAR R$100,00.

2.

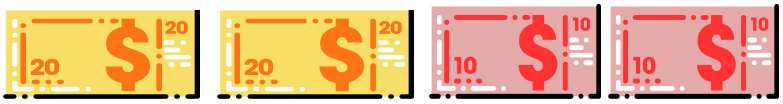

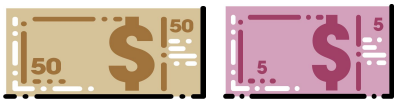

UTILIZANDO AS CÉDULAS DISPONÍVEIS NO QUADRO CINZA, COMPLETE OS DEMAIS QUADROS ATÉ ATINGIREM O VALOR DE R$100,00.

Atividades complementares MAT1_16GRM08

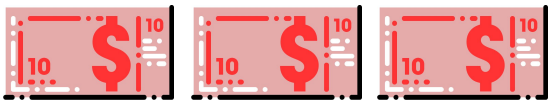

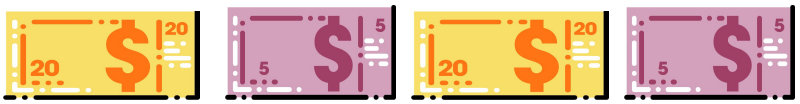

CÉDULAS DISPONÍVEIS

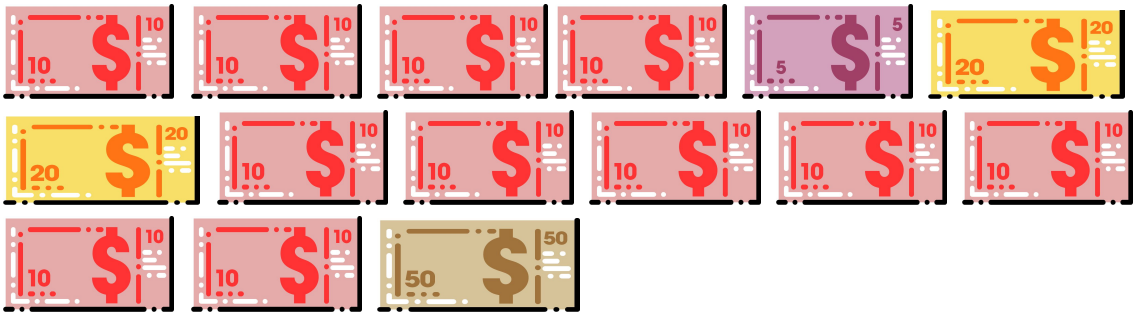

Atividades complementares MAT1_16GRM08

3.

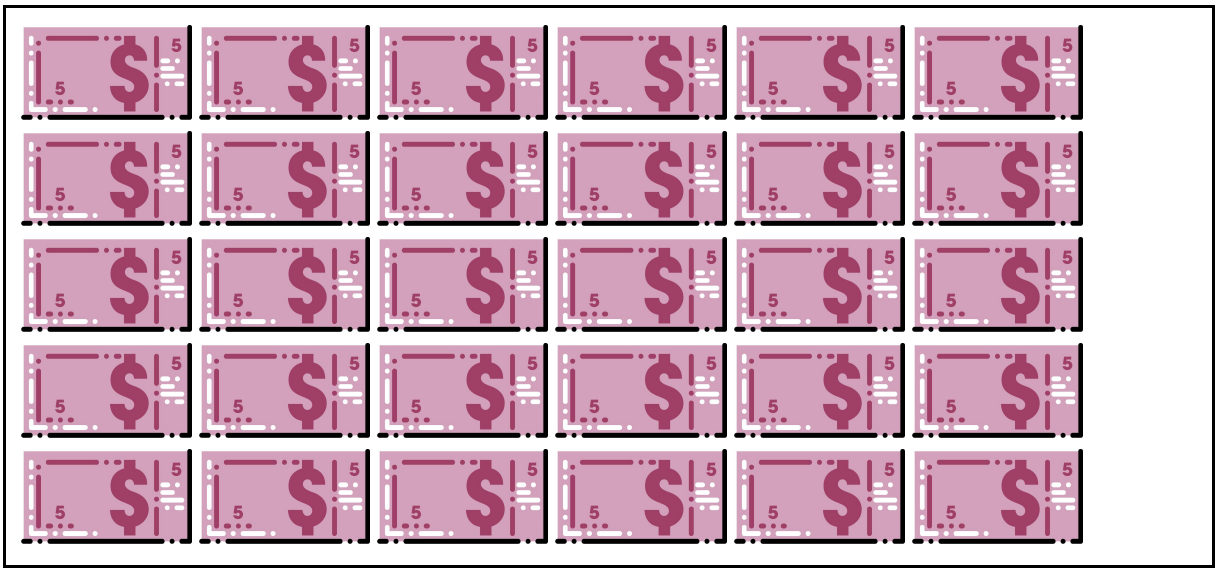

DESAFIO

NO QUADRO ABAIXO TEMOS MUITAS CÉDULAS DE CINCO REAIS. AGRUPE-AS ATÉ A QUANTIA DE R$100,00. DEPOIS RESPONDA ÀS PERGUNTAS:

A) QUANTAS CÉDULAS DE R$ 5,00 VOCÊ UTILIZOU PARA FORMAR R$ 100,00?

( ) 10 CÉDULAS ( ) 15 CÉDULAS ( ) 20 CÉDULAS

B) QUE VALOR RESTOU?

_____