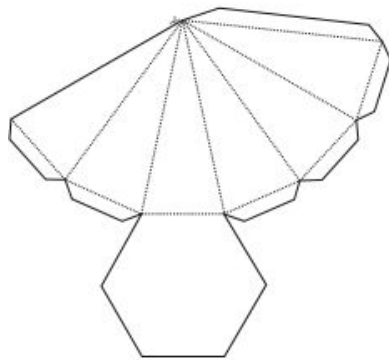


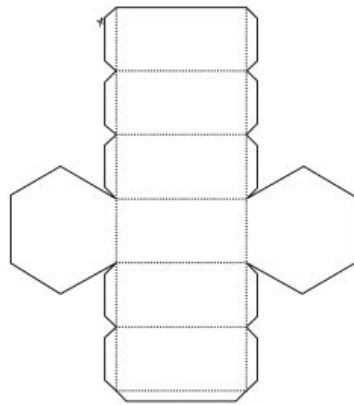
Resolução da atividade complementar - MAT4_20GEO06

ATIVIDADE COMPLEMENTAR 1


DESAFIO



Pirâmide de base hexagonal

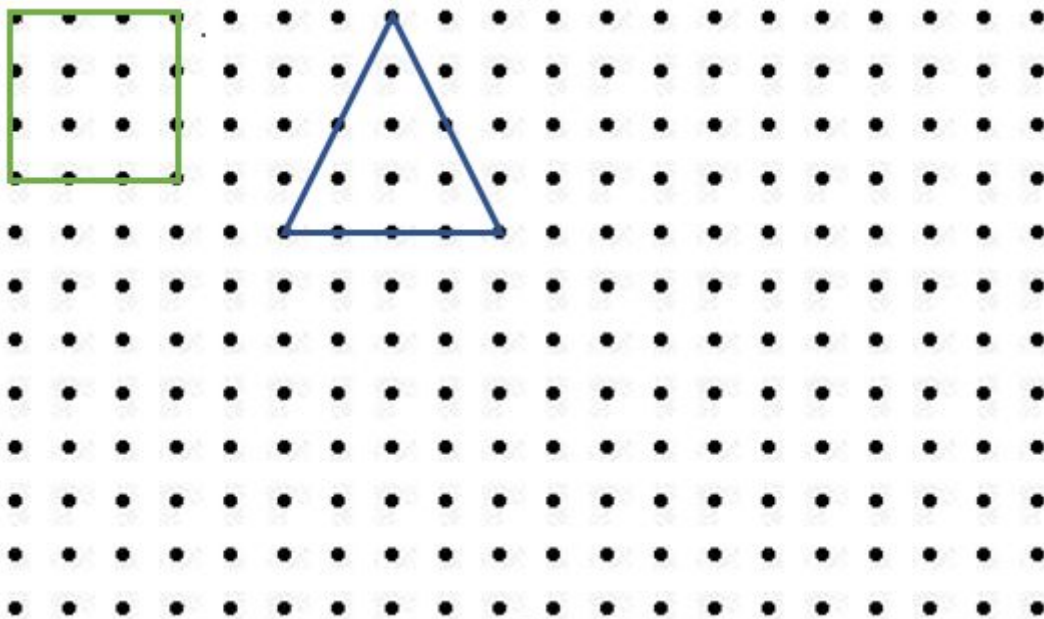


Prisma de base hexagonal



ATIVIDADE COMPLEMENTAR 2

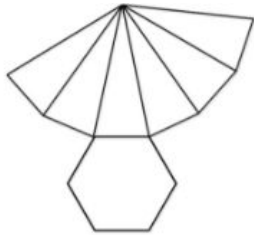
Os alunos construirão um quadrado e um triângulo na malha abaixo. Veja:



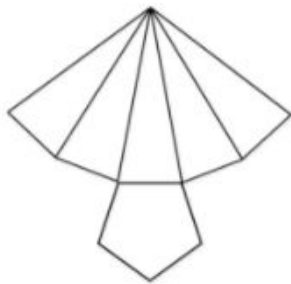
ATIVIDADE COMPLEMENTAR 3

Leia as características do poliedro abaixo e faça um X na planificação correspondente.

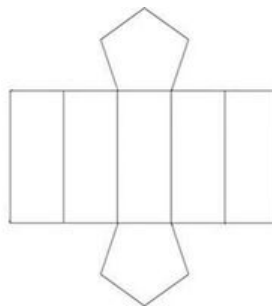
(a)



(b)



(c)



Meu poliedro tem um vértice, base pentagonal e faces triangulares.



Resposta: Letra b.