AGORA, DESCUBRA QUANTOS PONTOS A MAIS SÃO NECESSÁRIOS PARA COMPLETAR O NÚMERO DADO.

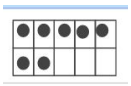	**15**	
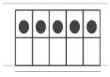		
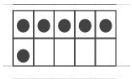		
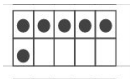		

AGORA, DESCUBRA QUANTOS PONTOS A MAIS SÃO NECESSÁRIOS PARA COMPLETAR O NÚMERO DADO.

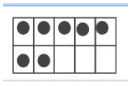	**15**	
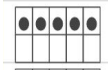		
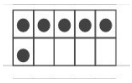		
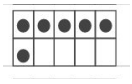		